DATA COLLECTION

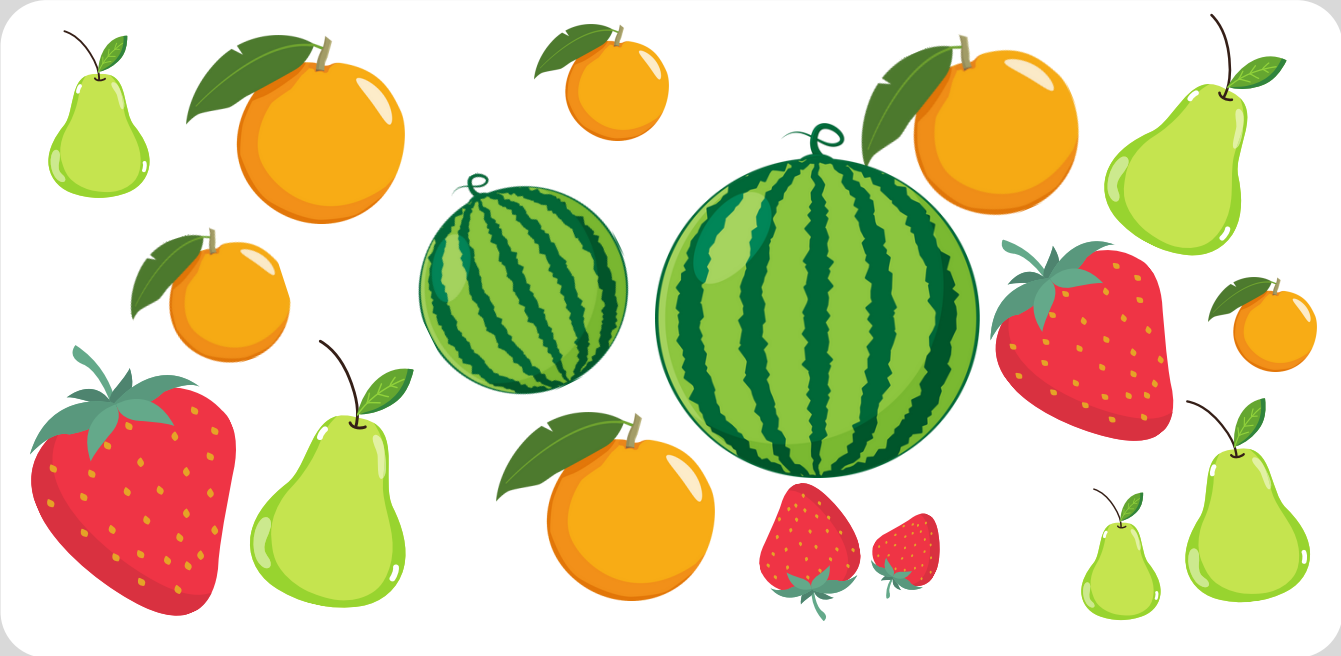

Count the number of each item, and complete the questions below:

1. Total number:				
2. Write in tally marks:				

3.

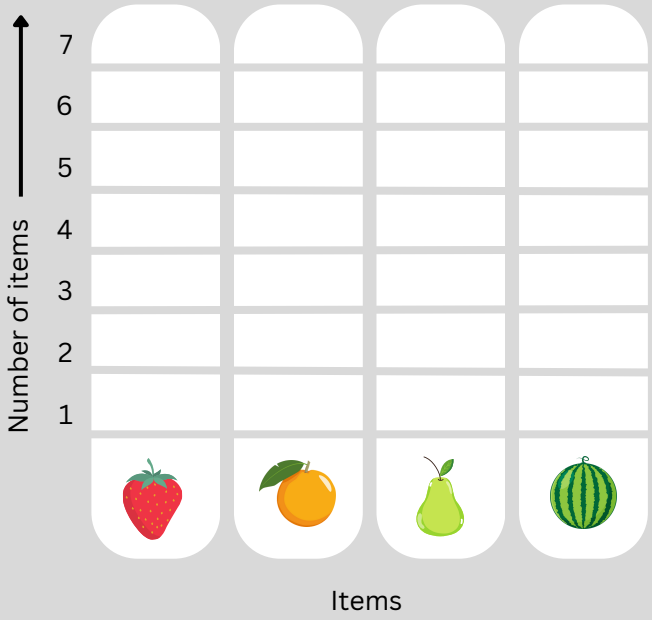

Complete the graph:

4. The most common item is:

5. The least common item is:

DATA COLLECTION

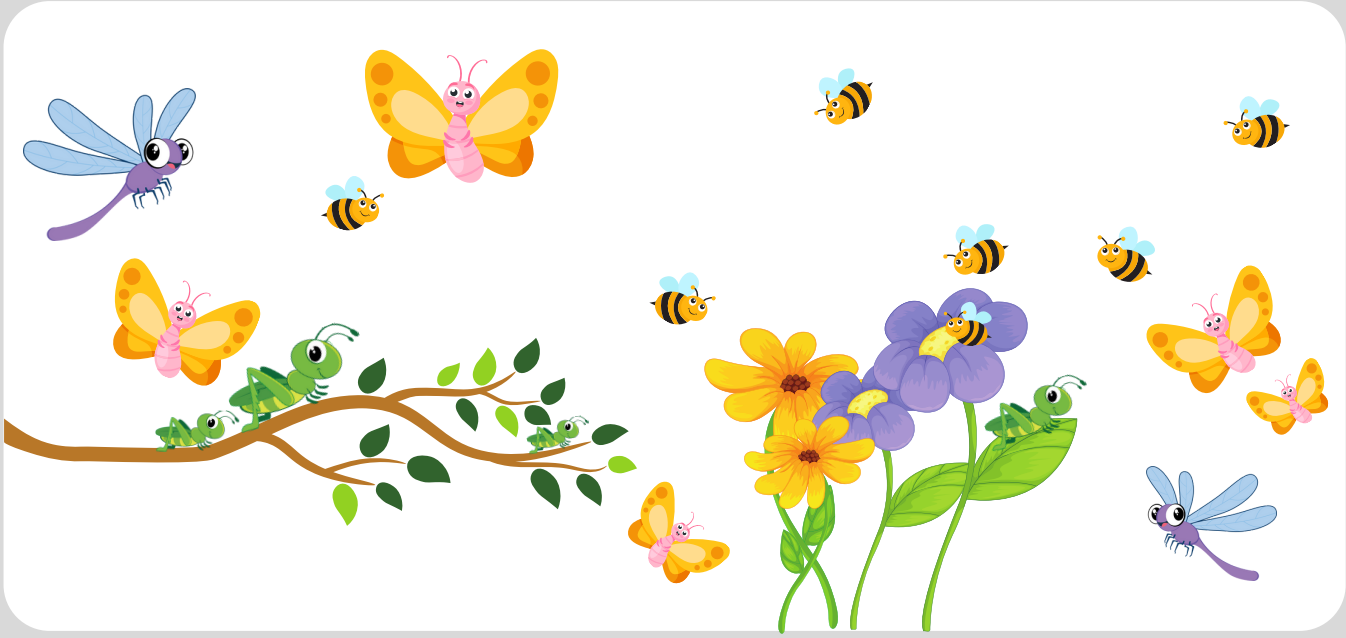

Count the number of each item, and complete the questions below:

1. Total number:				
2. Write in tally marks:				

3.

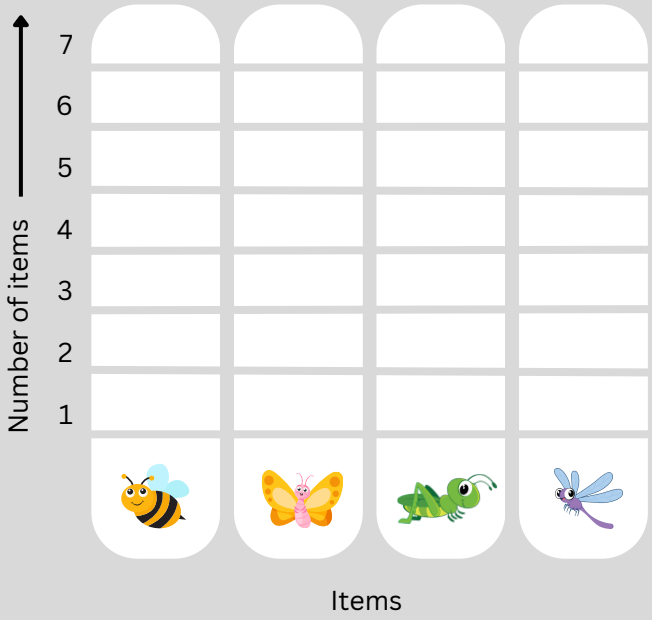

Complete the graph:

4. The most common item is:

5. The least common item is: